SAMPLE TEST GATE B – GRADES 6 – 7

Student Name _____

1.

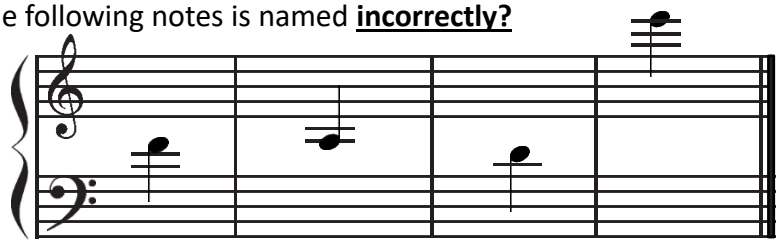

Which of the following notes is named **incorrectly?**

a. F b. A c. B d. E

2.

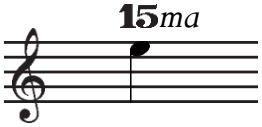

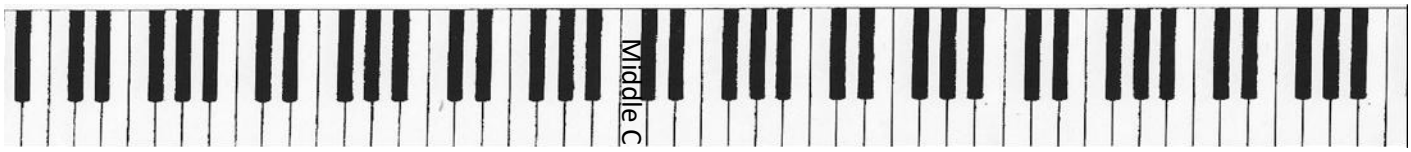

Put an X on the key that is the correct pitch written on the staff?

3. Which of the following intervals is labeled **correctly**?

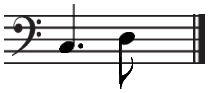

a. P2

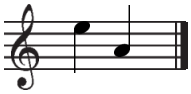

b. m6

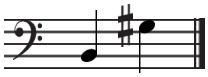

c. M6

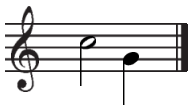

d. M4

4. What is the key signature of the **parallel minor** of F Major?

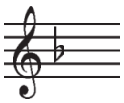

a.

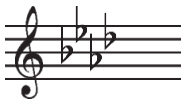

b.

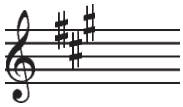

c.

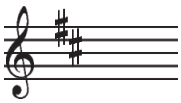

d.

5.

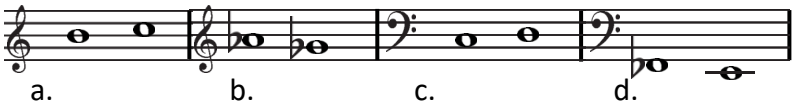

Which of these is a half step?

a. b. c. d.

6. In $\frac{2}{4}$ time, an eighth note gets how many counts, or beats?

a. one b. one-half c. one and a half d. three

Student Name_____

7.

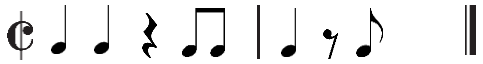

Which rest is needed to complete the measure?

a. b. 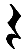 c. 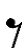 d. none of the above

8.

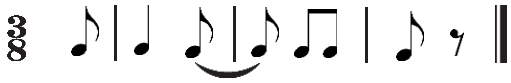

In this rhythmic example, on what beat or count is the eighth rest?

a. beat 1 b. beat 2 c. beat 3 d. the "and" after beat 1

9. Another name for cut time is:

a. two time b. double time c. half time d. alla breve

10.

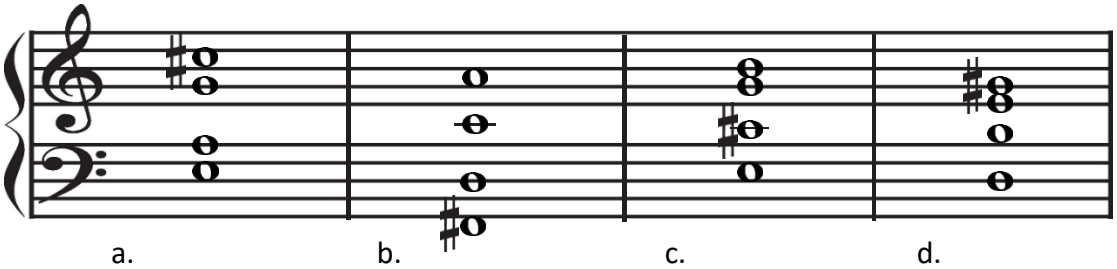

Which of the following chords is the **Dominant** in A Major?

a. b. c. d.

11.

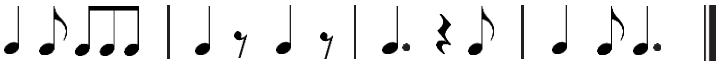

Circle the correct time signature for this rhythmic phrase.

a. $\frac{2}{4}$ b. $\frac{3}{4}$ c. $\frac{6}{8}$ d. none of the above

12.

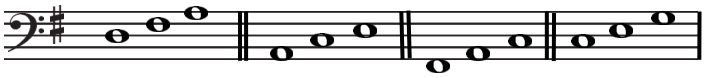

Which of the following chords is the **Supertonic** of G Major?

a. b. c. d.

13.

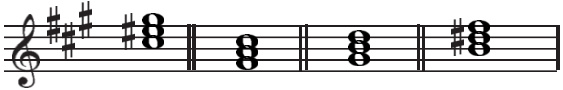

Which of the following triads is the **Dominant** of f# minor?

a. b. c. d.

14. Which dynamics are listed from **loudest to softest**?

a. *f mf p mp* b. *ff mf f mp* c. *f mf pp mp* d. *ff mf p pp*

Student Name_____

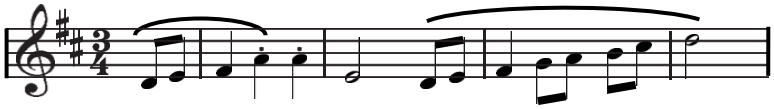

Use this musical example to answer the next four questions.

15. In what key is the piece written?

a. G Major b. d minor c. D Major d. b minor

16. The first two notes of the example are known as:

a. anticipation b. appoggiatura c. anacrusis d. arco

17. In what measure are there staccato notes?

a. the first b. the second c. the third d. the fourth

18. What do the curved lines over the notes indicate?

a. play louder b. connect the notes c. separate the notes d. hold back

19. Which of the following is a natural minor scale?

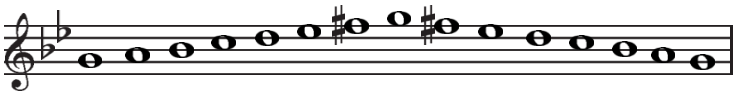

a.

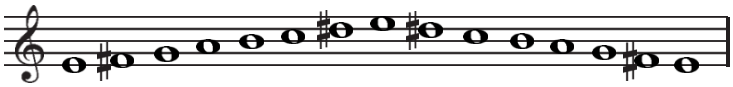

b.

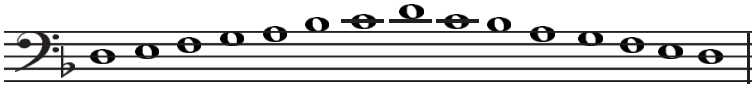

c.

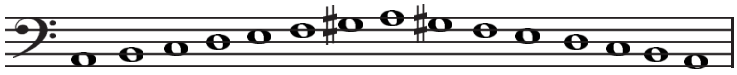

d.

20. What is the key signature for *Bb* Major?

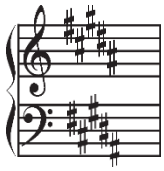

a.

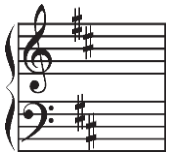

b.

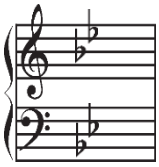

c.

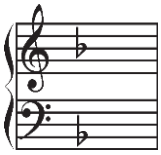

d.

21. What is the relative Major key to c minor?

a. E*b* b. *Bb* c. C d. A

Student Name_____

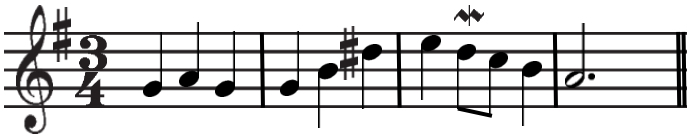

Use this musical example to answer the next three questions.

22. What is the name of the chord in measure two?

a. G dim. b. G Aug. c. B min. d. B Maj.

23. What type of ornament is in measure three?

a. trill b. tremolo c. passing tone d. mordent

24. What is the function of the dot in measure four?

a. it doubles the note value b. it acts the same as a fermata

c. it adds ½ the value of the note before d. none of the above

25. What compositional style is used in a 2-part Invention?

a. syncopation b. Alberti Bass c. contrary motion d. counterpoint

26.

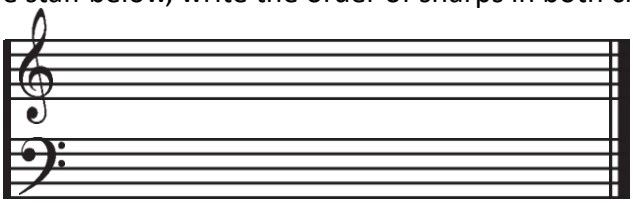

On the staff below, write the order of sharps in both clefs.

27. Which of the following time signatures is asymmetrical meter?

a. $\frac{5}{4}$ b. $\frac{6}{8}$ c. $\frac{6}{4}$ d. $\frac{12}{8}$

28. If you were to transpose a melody from the original key of E Major, down a minor 3rd, what is the new key?

a. c# minor b. C# Major c. C Major d. c minor

29. What is the term that refers to the note that receives one beat in a measure?

a. beat unit b. cadence c. tenuto d. motive

30. Which of the following terms means the **<u>opposite</u>** of *gradually faster*?

a. piu mosso b. ritardando c. accelerando d. animato